I have the six robots parts shown in the box.

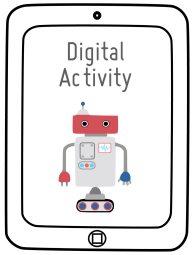

Can you fill the empty boxes in this diagram with the missing pieces?

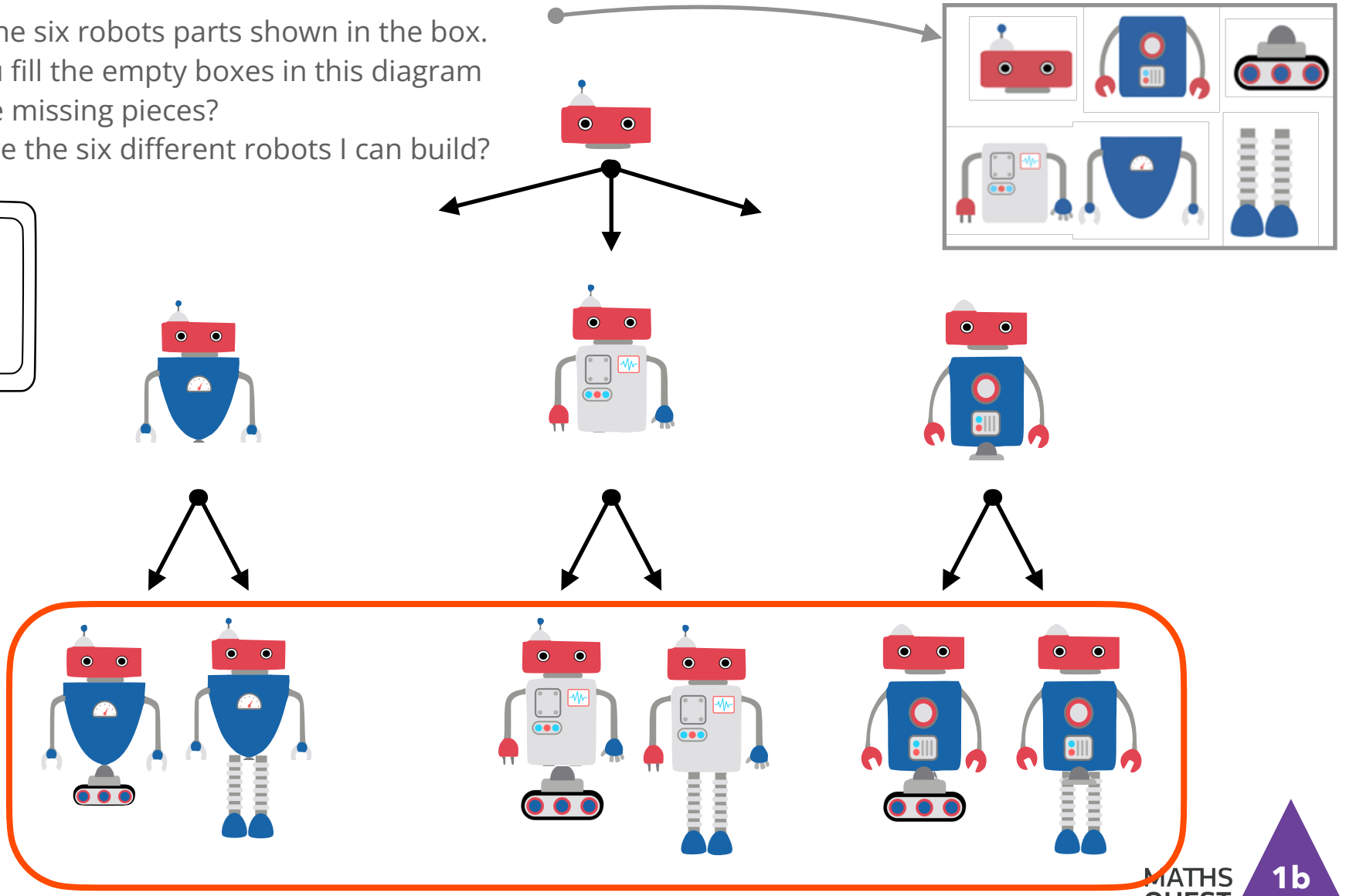

What are the six different robots I can build?

Name/s: _____

MATHS QUEST 1b

Copyright © 2023 Australasian Problem Solving Mathematical Olympiads (APSMO) Inc. All rights reserved.

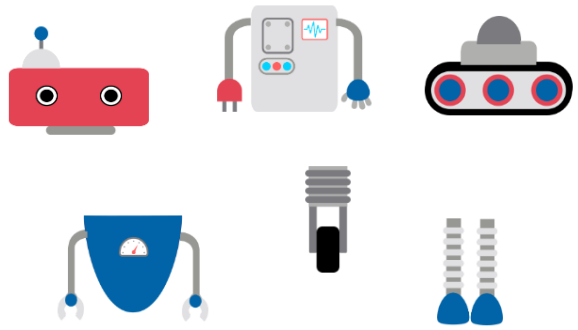

How many different robots can I make with these parts?

6

Name/s: _____

MATHS QUEST 2

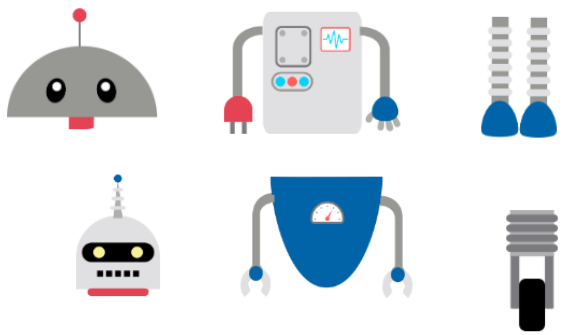

How many different robots can I make with these parts?

8

Name/s: _____

MATHS QUEST 3

Copyright © 2023 Australasian Problem Solving Mathematical Olympiads (APSMO) Inc. All rights reserved.

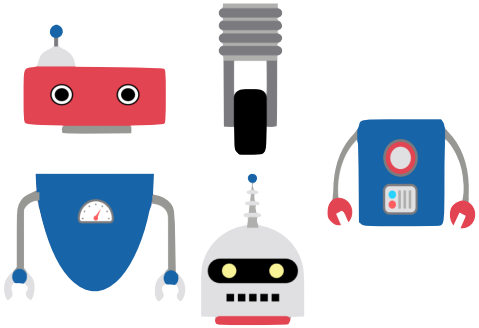

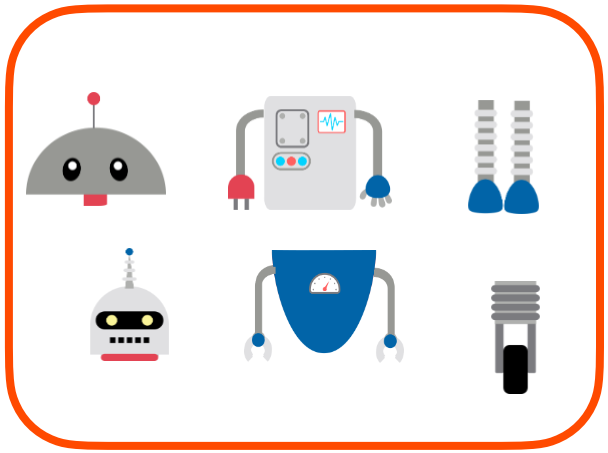

Which set of parts will let me make the most robots?

Name/s: _____

MATHS QUEST 4

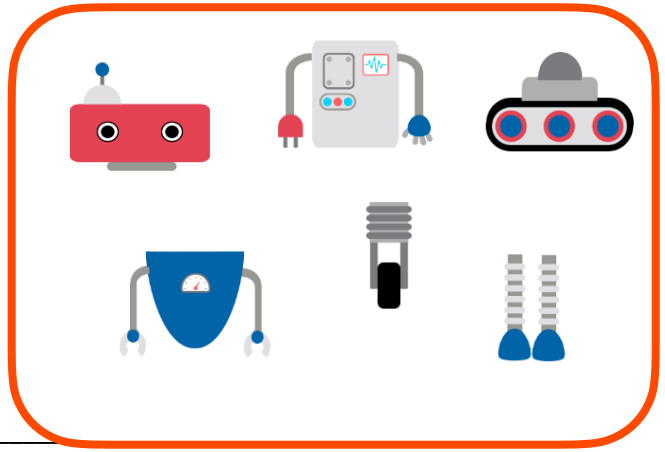

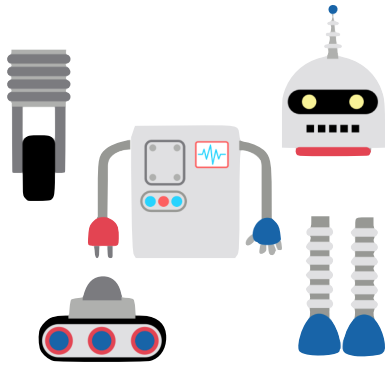

Which set of parts will let me make the most robots?

Name/s: _____

MATHS QUEST

Copyright © 2023 Australasian Problem Solving Mathematical Olympiads (APSMO) Inc. All rights reserved.